Cambridge International AS & A Level

Cambridge International Examinations
Cambridge International Advanced Subsidiary and Advanced Level

GEOGRAPHY **9696/31**

Paper 3 Advanced Physical Geography Options **October/November 2018**

INSERT

1 hour 30 minutes

2855375342-I

READ THESE INSTRUCTIONS FIRST

This Insert contains all the resources referred to in the questions.

This document consists of **4** printed pages.

DC (LK) 172116
© UCLES 2018

CAMBRIDGE International Examinations

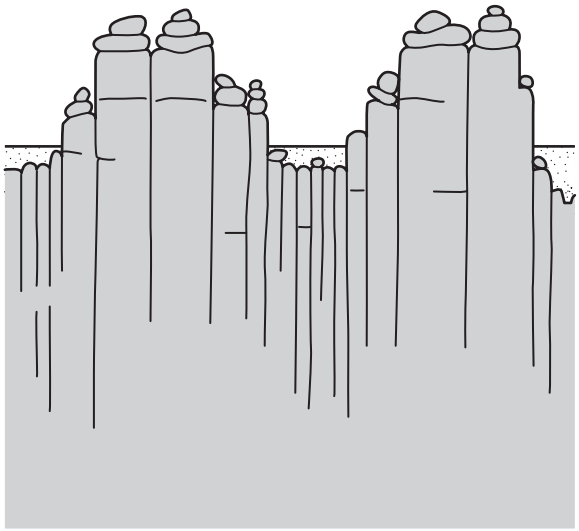

Fig. 1.1 for Question 1

Granite landforms in a tropical environment

Key

weathered rock

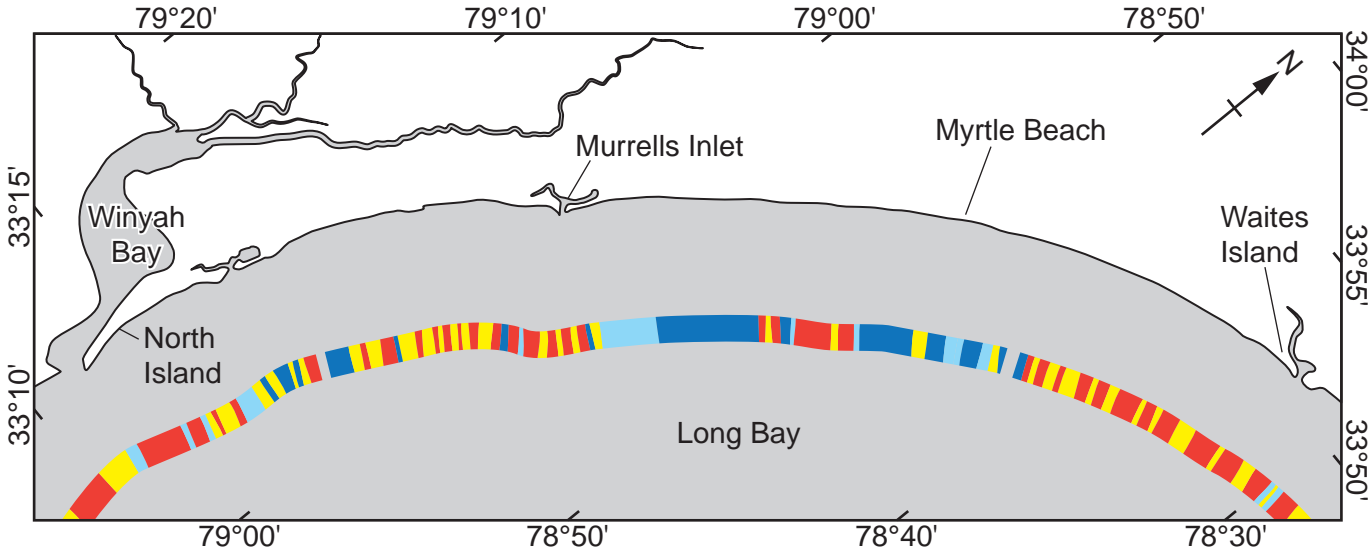

Fig. 4.1 for Question 4

Coastline change in Long Bay, South Carolina, USA, 1996–2000

Key

rate of coastline change (m / year)

landward (erosion) seaward (deposition)

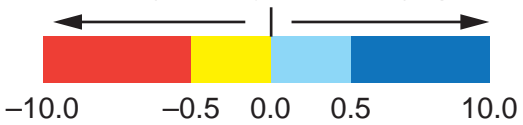

0 10 km

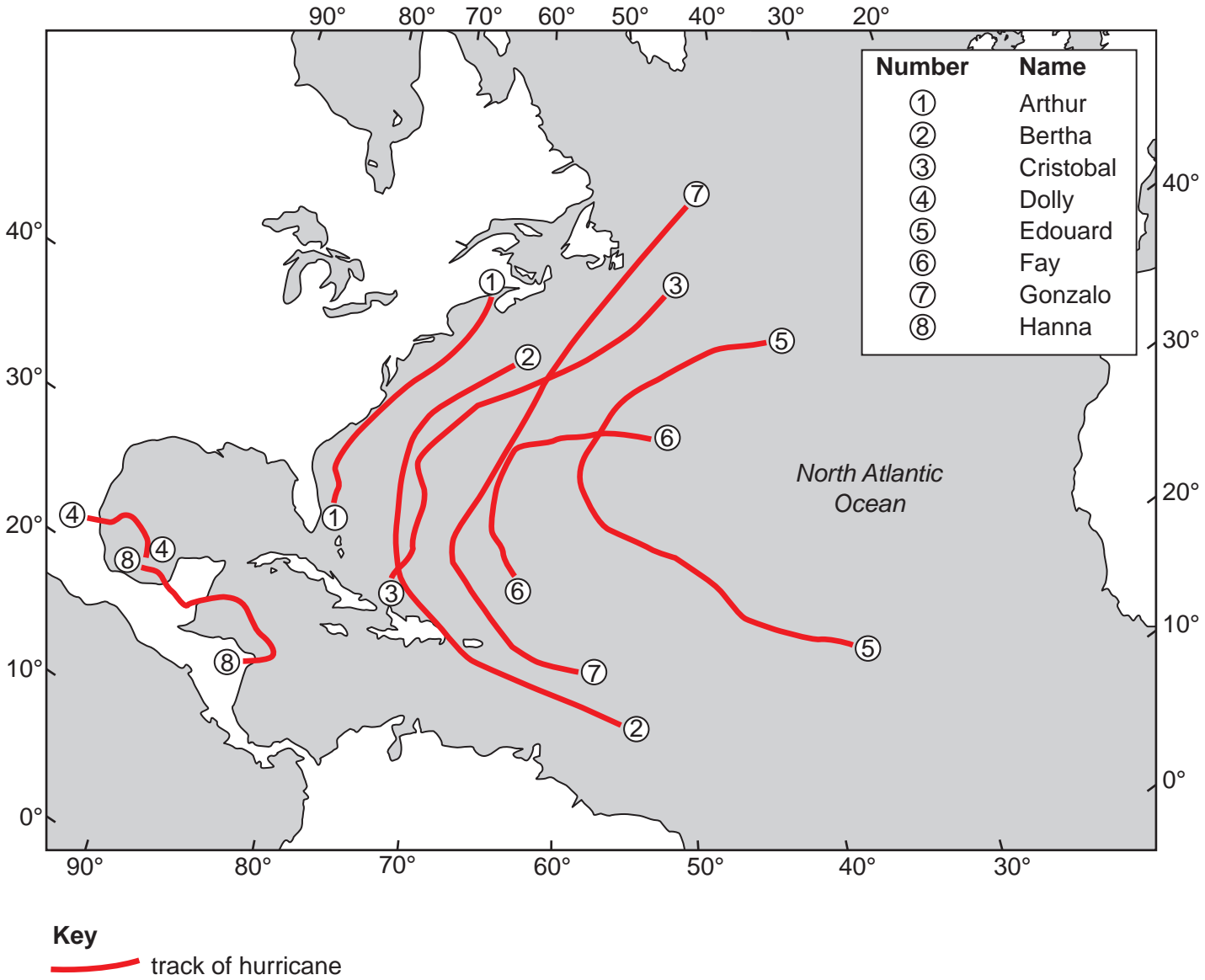

Fig. 7.1 for Question 7

Tracks for selected hurricanes in the Atlantic Ocean, 2014

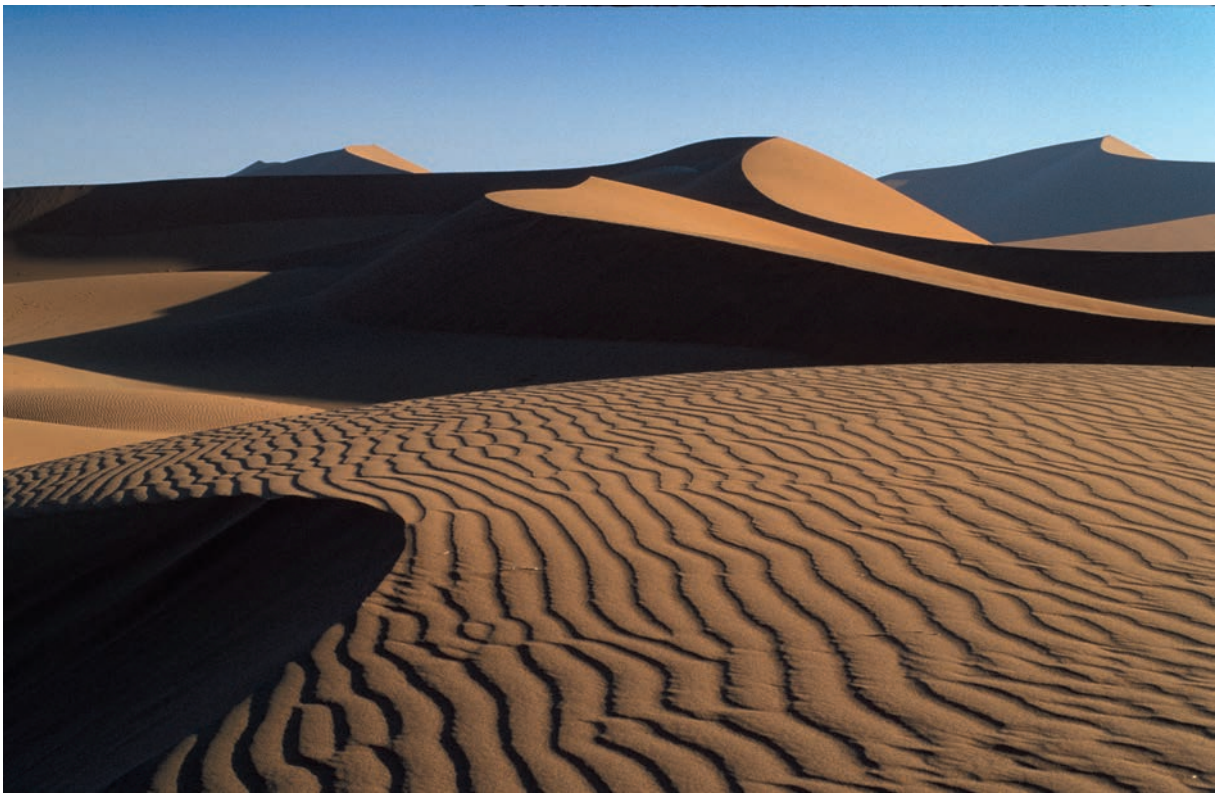

Fig. 10.1 for Question 10

Sand dunes in a hot arid environment

Permission to reproduce items where third-party owned material protected by copyright is included has been sought and cleared where possible. Every reasonable effort has been made by the publisher (UCLES) to trace copyright holders, but if any items requiring clearance have unwittingly been included, the publisher will be pleased to make amends at the earliest possible opportunity.

To avoid the issue of disclosure of answer-related information to candidates, all copyright acknowledgements are reproduced online in the Cambridge International Examinations Copyright Acknowledgements Booklet. This is produced for each series of examinations and is freely available to download at www.cie.org.uk after the live examination series.

Cambridge International Examinations is part of the Cambridge Assessment Group. Cambridge Assessment is the brand name of University of Cambridge Local Examinations Syndicate (UCLES), which is itself a department of the University of Cambridge.

© UCLES 2018